Partitioning and Labeling Numberline Fractions

Name:

1)

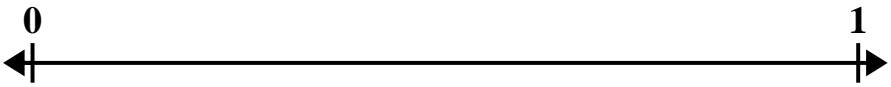

Partition into 6 equal pieces and label each partition.

2)

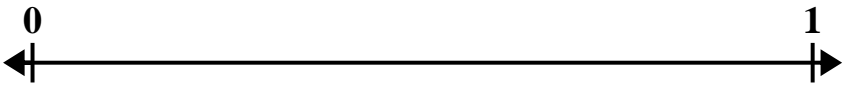

Partition into 3 equal pieces and label each partition.

3)

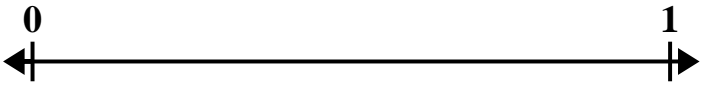

Partition into 8 equal pieces and label each partition.

4)

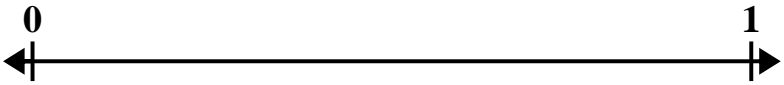

Partition into 4 equal pieces and label each partition.

5)

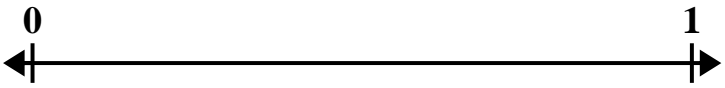

Partition into 2 equal pieces and label each partition.

Partitioning and Labeling Numberline Fractions Name: **Answer Key**

1)

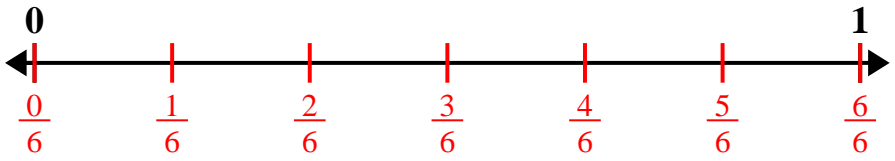

Partition into 6 equal pieces and label each partition.

2)

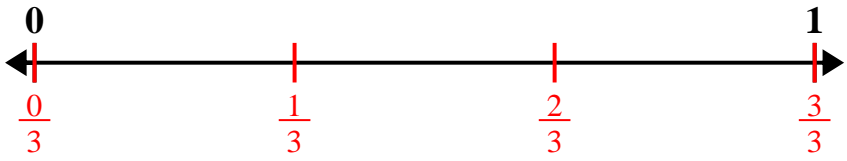

Partition into 3 equal pieces and label each partition.

3)

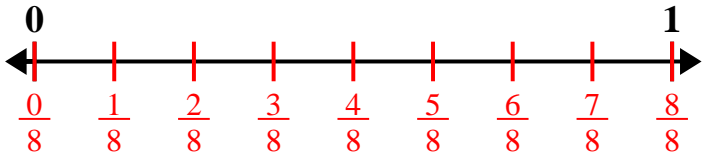

Partition into 8 equal pieces and label each partition.

4)

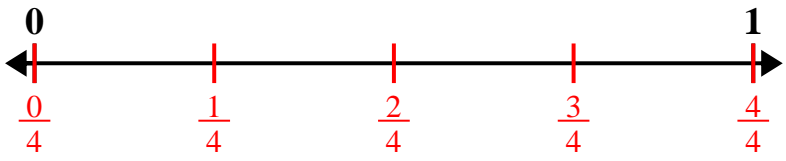

Partition into 4 equal pieces and label each partition.

5)

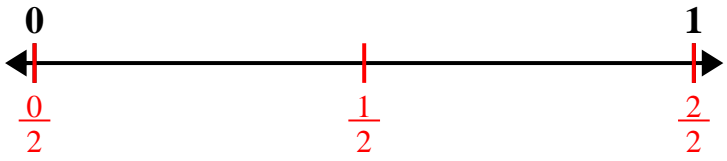

Partition into 2 equal pieces and label each partition.

1-10	90	80	70	60	50	40	30	20	10	0

Partitioning and Labeling Numberline Fractions

Name:

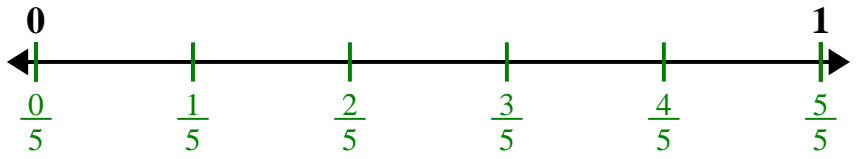

Ex) Partition into 5 equal pieces and label each partition.

1)

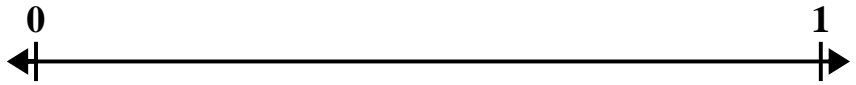

Partition into 6 equal pieces and label each partition.

2)

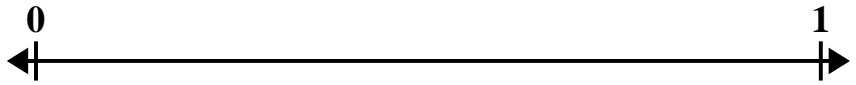

Partition into 3 equal pieces and label each partition.

3)

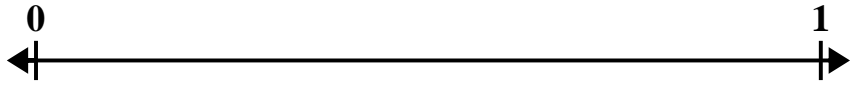

Partition into 8 equal pieces and label each partition.

4)

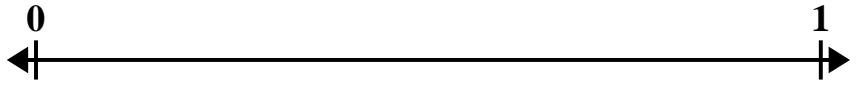

Partition into 4 equal pieces and label each partition.

5)

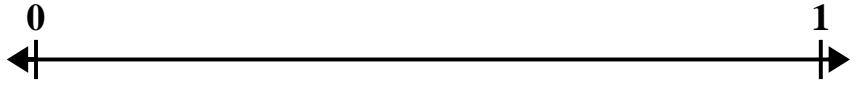

Partition into 2 equal pieces and label each partition.