Visual Division

Name:

Use the shapes provided to answer the questions.

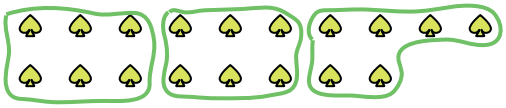

Ex) How many groups of 6 can you make with the 18 shapes below?

1)

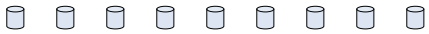

How many groups of 3 can you make with the 9 shapes below?

2)

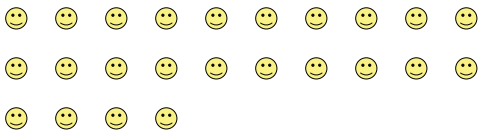

How many groups of 4 can you make with the 24 shapes below?

3)

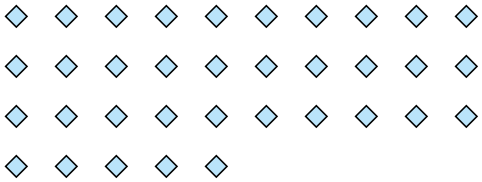

How many groups of 7 can you make with the 35 shapes below?

4)

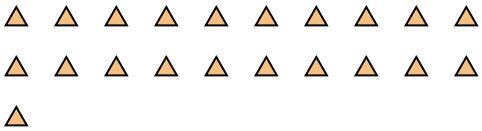

How many groups of 3 can you make with the 21 shapes below?

5)

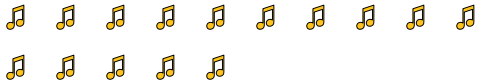

How many groups of 5 can you make with the 15 shapes below?

6)

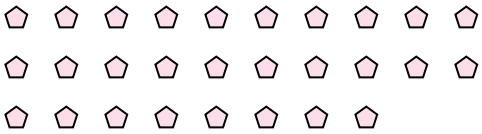

How many groups of 7 can you make with the 28 shapes below?

7)

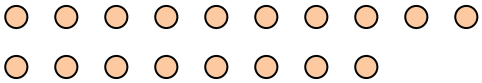

How many groups of 6 can you make with the 18 shapes below?

8)

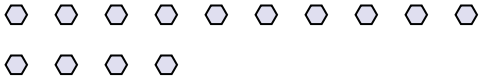

How many groups of 2 can you make with the 14 shapes below?

9)

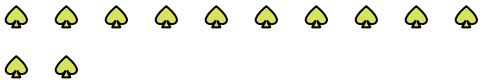

How many groups of 3 can you make with the 12 shapes below?

10)

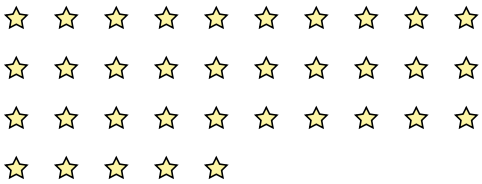

How many groups of 7 can you make with the 35 shapes below?

11)

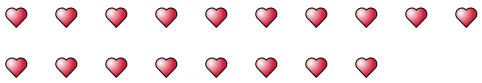

How many groups of 6 can you make with the 18 shapes below?

Answers

Ex. 3

1. _____
2. _____
3. _____
4. _____
5. _____
6. _____
7. _____
8. _____
9. _____
10. _____
11. _____

1-10	91	82	73	64	55	45	36	27	18	9
11	0									

Visual Division

Name: **Answer Key**

Use the shapes provided to answer the questions.

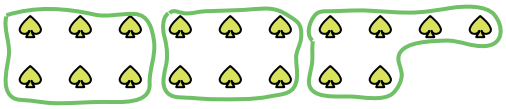

Ex) How many groups of 6 can you make with the 18 shapes below?

1)

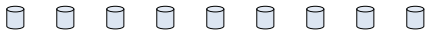

How many groups of 3 can you make with the 9 shapes below?

2)

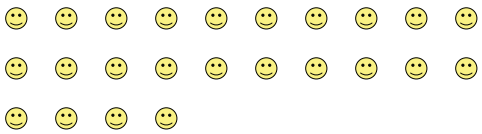

How many groups of 4 can you make with the 24 shapes below?

3)

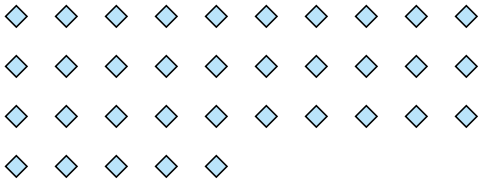

How many groups of 7 can you make with the 35 shapes below?

4)

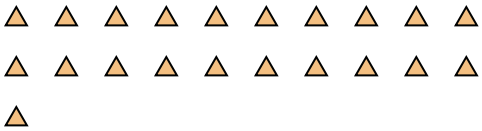

How many groups of 3 can you make with the 21 shapes below?

5)

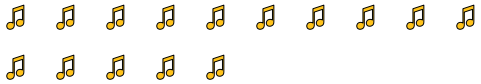

How many groups of 5 can you make with the 15 shapes below?

6)

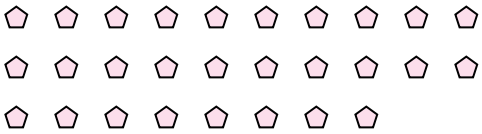

How many groups of 7 can you make with the 28 shapes below?

7)

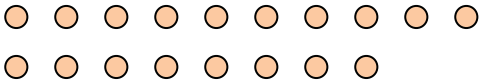

How many groups of 6 can you make with the 18 shapes below?

8)

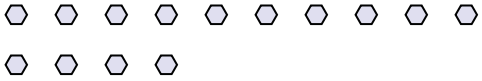

How many groups of 2 can you make with the 14 shapes below?

9)

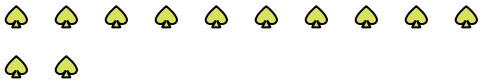

How many groups of 3 can you make with the 12 shapes below?

10)

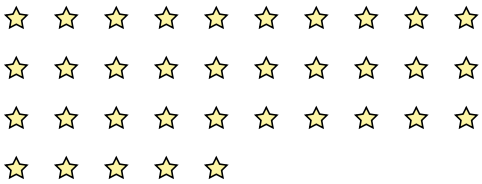

How many groups of 7 can you make with the 35 shapes below?

11)

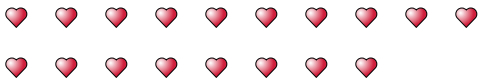

How many groups of 6 can you make with the 18 shapes below?

Answers

Ex.	3
1.	3
2.	6
3.	5
4.	7
5.	3
6.	4
7.	3
8.	7
9.	4
10.	5
11.	3

1-10	91	82	73	64	55	45	36	27	18	9
11	0									